Integers

Grade 6 Number Line Worksheet

Date:_____ Name:_____

LET'S MAKE LEARNING FUN

1.

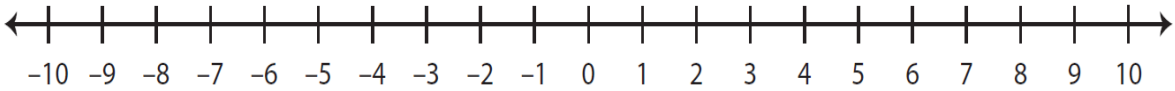

Answer the following questions using the number line provided.

a. 2 unit to the left of 8 is _____

b. 3 units to the right of -7 is _____

c. 4 units to the left of -2 is _____

d. 5 units to the right of -3 is _____

e. 3 units to the left of 4 is _____

f. 6 units to the right of -1 is _____

g. 4 units to the left of 0 is _____

2.

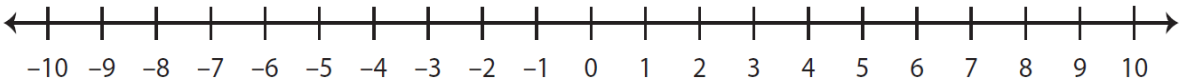

Mark the the following integers on the number line provided.

a. (i) 3 (ii) -4 (iii) 9 (iv) -8

3.

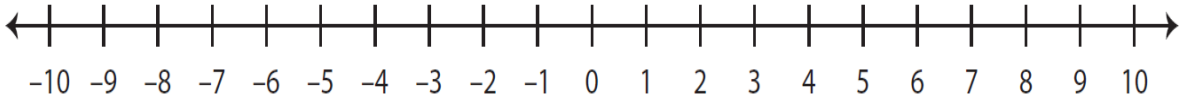

Mark the the following integers on the number line provided.

a. (i) -5 (ii) -2 (iii) 1 (iv) 7

Integers

Grade 6 Number Line Answer Sheet

1.

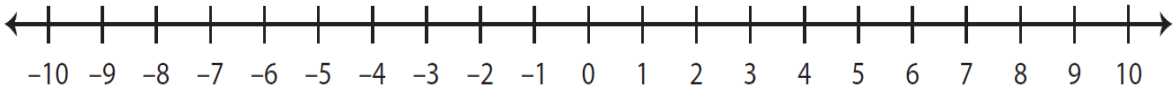

Answer the following questions using the number line provided.

a. 2 unit to the left of 8 is **6**

b. 3 units to the right of -7 is **-4**

c. 4 units to the left of -2 is **-6**

d. 5 units to the right of -3 is **2**

e. 3 units to the left of 4 is **1**

f. 6 units to the right of -1 is **5**

g. 4 units to the left of 0 is **-4**

2.

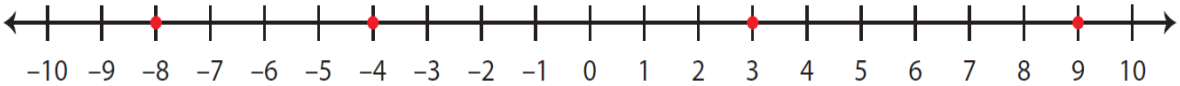

Mark the the following integers on the number line provided.

a. (i) 3 (ii) -4 (iii) 9 (iv) -8

3.

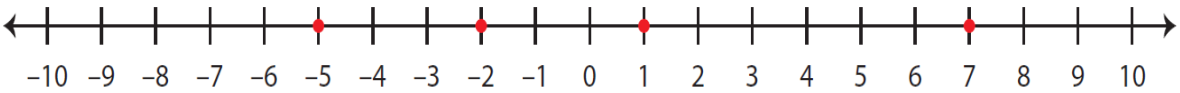

Mark the the following integers on the number line provided.

a. (i) 7 (ii) -2 (iii) -5 (iv) 1